Centre Number	Candidate Number	Name

UNIVERSITY OF CAMBRIDGE INTERNATIONAL EXAMINATIONS
International General Certificate of Secondary Education

GEOGRAPHY **0460/02**

Paper 2

May/June 2004

1 hour 30 minutes

INSERT 1

READ THESE INSTRUCTIONS FIRST

This insert contains Fig. 1 for Question 2, Fig. 2 for Question 3 and Fig. 5 for Question 6.

Write your Centre number, candidate number and name in the spaces provided and attach it to your answer paper/answer booklet.

This document consists of **3** printed pages and **1** blank page.

(DR) S57723/5
© UCLES 2004

UNIVERSITY of CAMBRIDGE
International Examinations

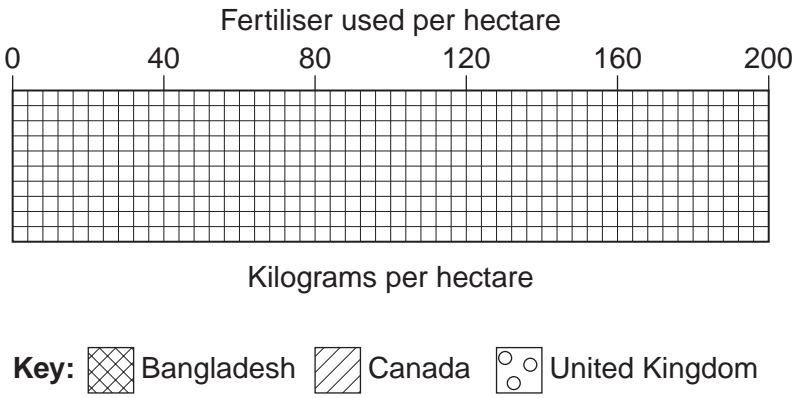

Fig. 1 for Question 2

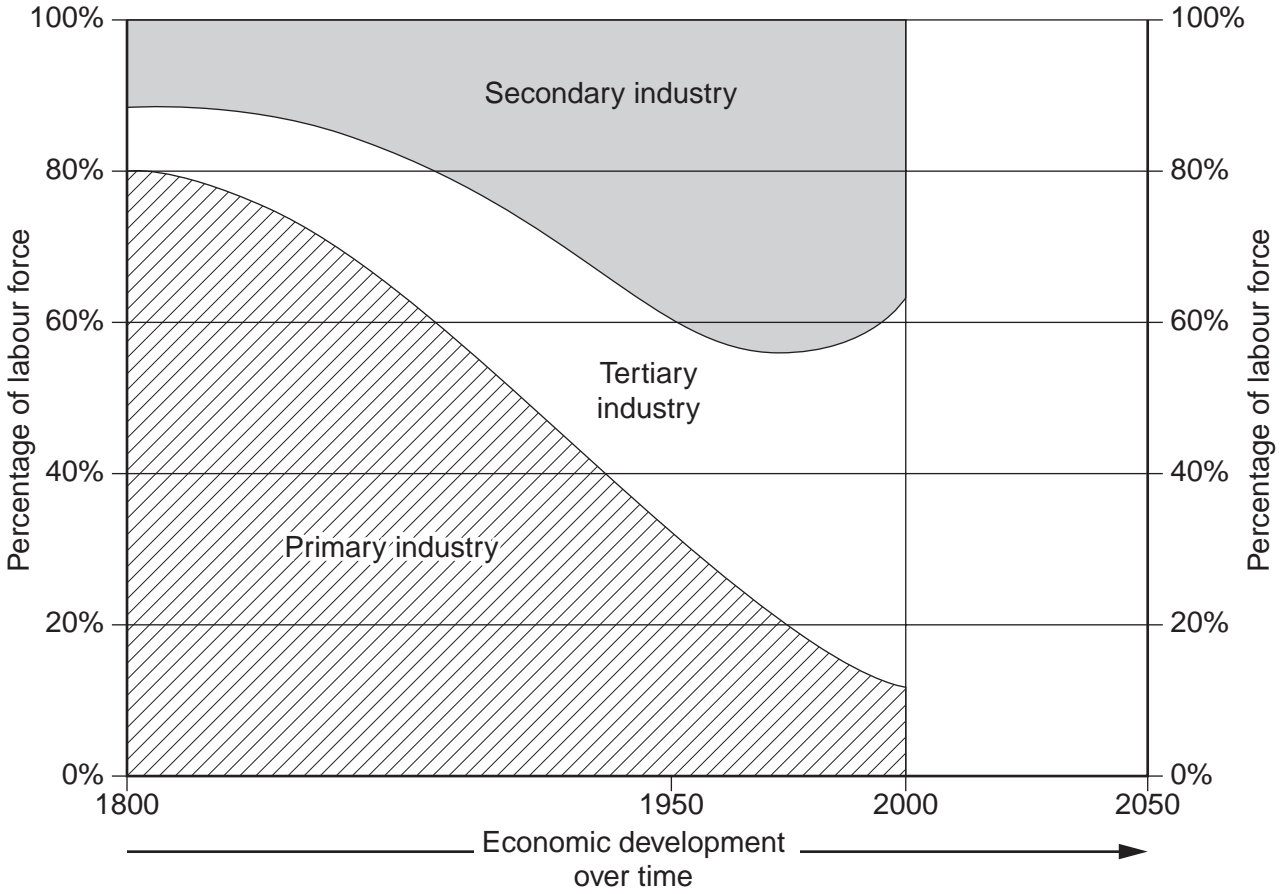

Fig. 2 for Question 3

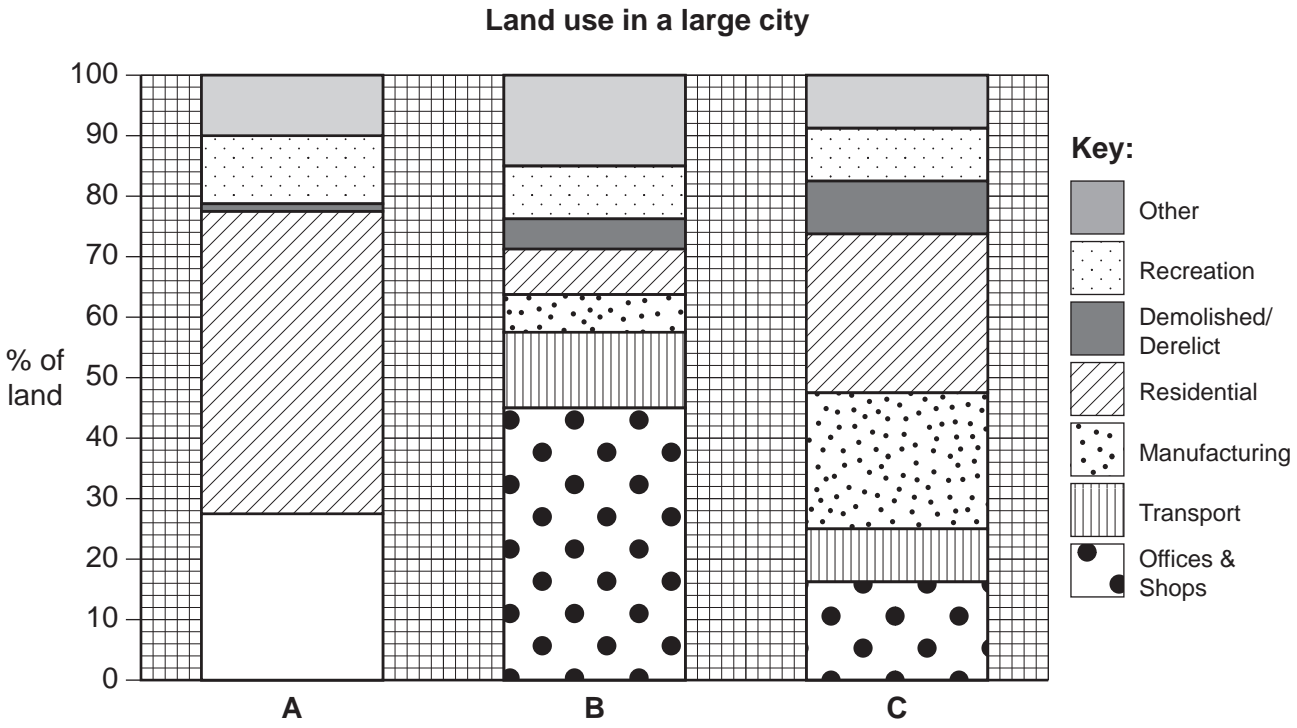

Fig. 5 for Question 6

BLANK PAGE

University of Cambridge International Examinations is part of the University of Cambridge Local Examinations Syndicate (UCLES) which is itself a department of the University of Cambridge.

© UCLES 2004

UNIVERSITY OF CAMBRIDGE INTERNATIONAL EXAMINATIONS
International General Certificate of Secondary Education

GEOGRAPHY **0460/02**

Paper 2

May/June 2004

1 hour 30 minutes

INSERT 2

READ THESE INSTRUCTIONS FIRST

This insert contains Photograph A for Question 3.

This document consists of **2** printed pages.

(DR) S57723/5
© UCLES 2004

UNIVERSITY of CAMBRIDGE
International Examinations

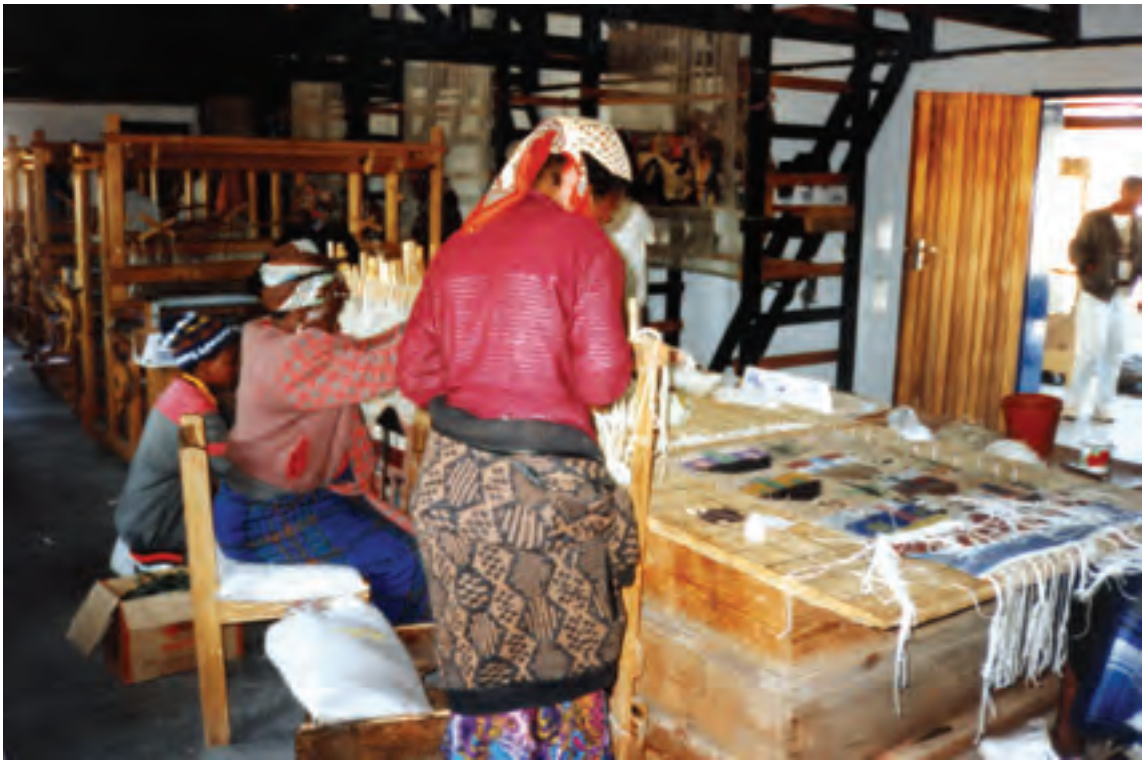

Photograph A for Question 3

University of Cambridge International Examinations is part of the University of Cambridge Local Examinations Syndicate (UCLES) which is itself a department of the University of Cambridge.

© UCLES 2004